# 6 Boundaries

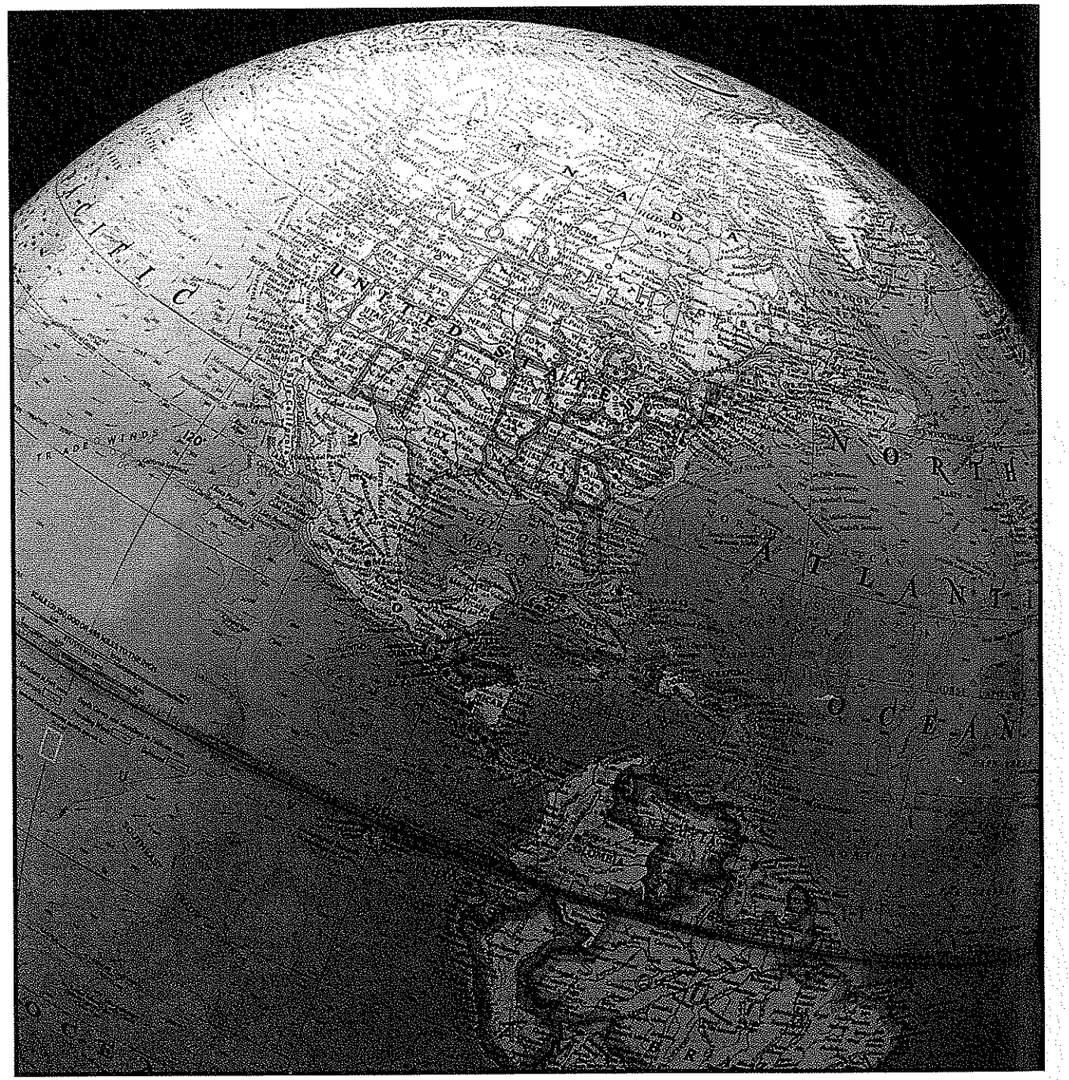

Can you see North America on this globe? North America has three large countries. They are Canada, Mexico, and the United States.

Can you see the edges or lines around each country? These are called **boundaries**. Boundaries show the end of one place and the beginning of another.



Name _____

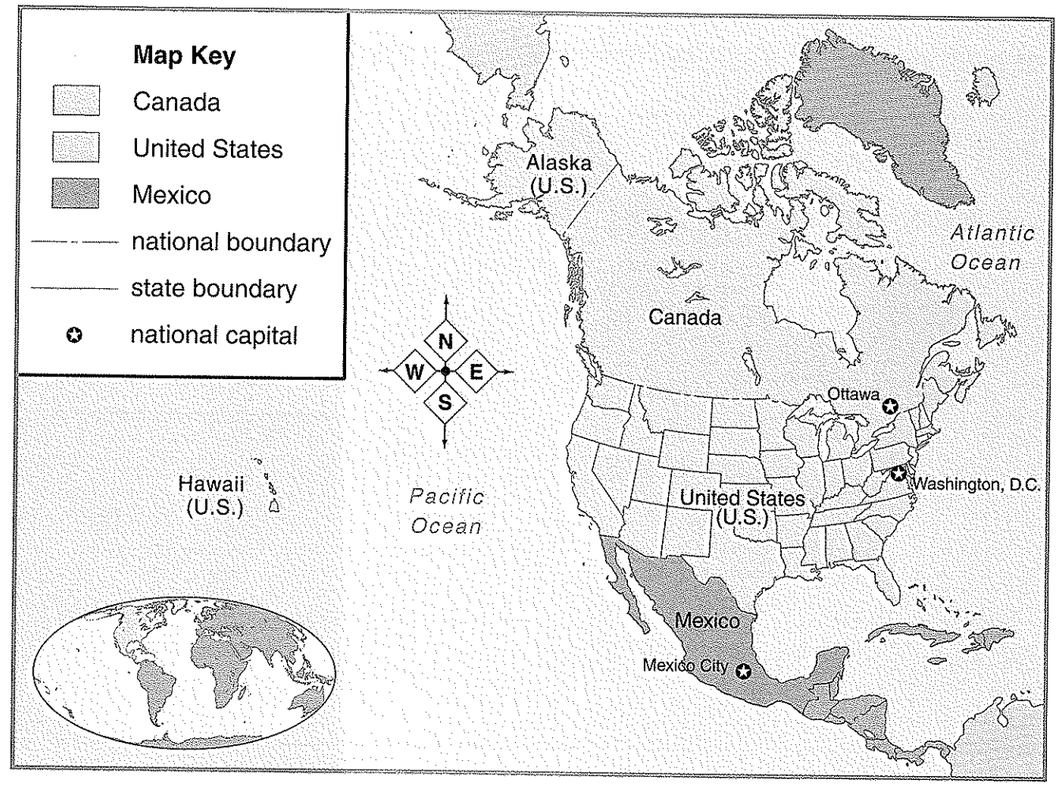


The small map shows where North America is in the world. The large map shows North America by itself.

Find the United States on the map. It is divided into 50 different states. A **state boundary** is shown with a solid black line. Alaska and Hawaii are states that are away from the rest of the United States. Find Alaska and Hawaii on the map. Circle them.

Canada is the country north of the United States. Mexico is the country south of the United States. Each country, or nation, has one capital city. The map key shows the symbols for a **national boundary** and a **national capital**. Circle one example of each symbol on the map.

# Finding Places in North America

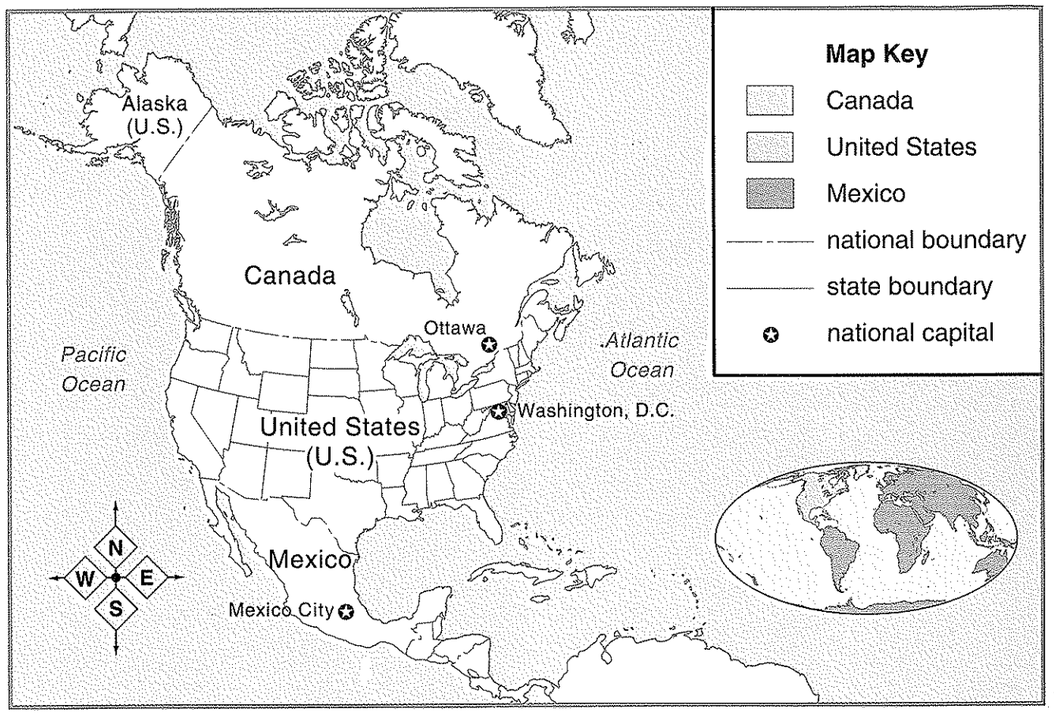


1. Color the United States green. Alaska and Hawaii are part of the U.S. Hawaii is not part of North America.
2. Color Canada yellow.
3. Color Mexico orange.
4. What is the capital of Mexico? _____
5. What is the capital of Canada? _____
6. What is the capital of the U.S.? _____
7. Circle the ocean name that is east of North America.
8. Put an **X** on the ocean name that is west of North America.



Name _____

# Finding Places in North America

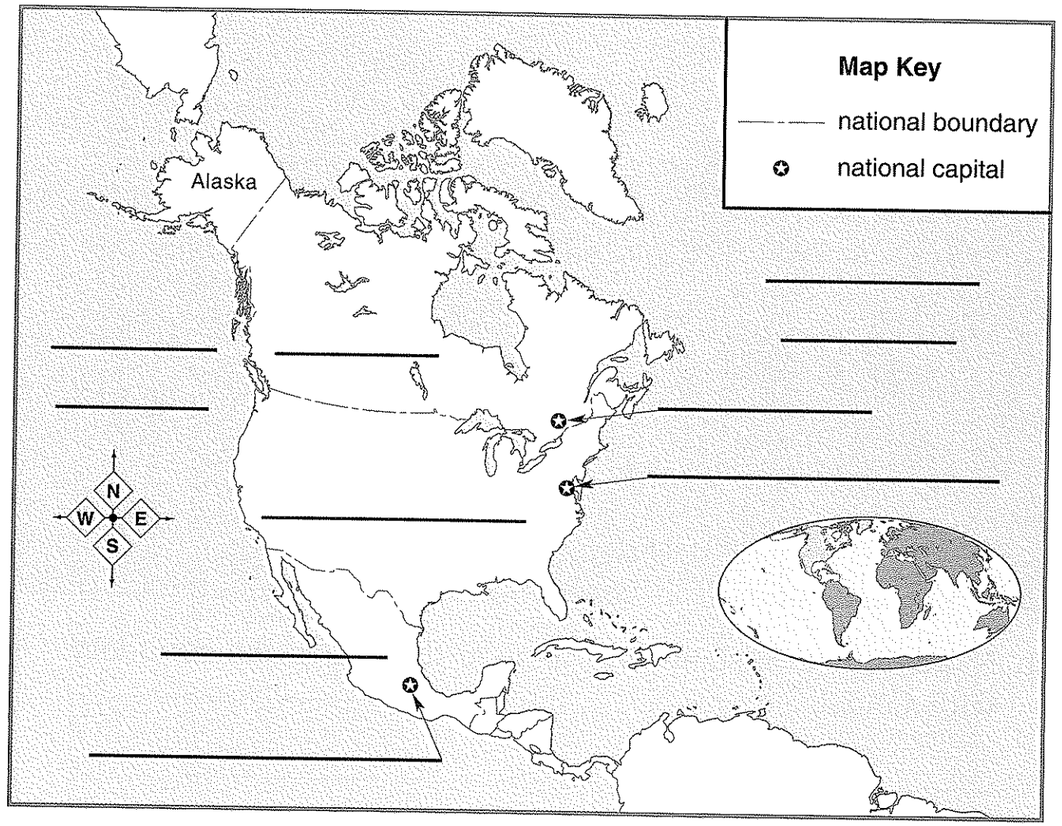


1. Write these names on the map where they belong.

| | | |
|---|---|---|
| Atlantic Ocean | Mexico | United States |
| Pacific Ocean | Canada | Washington, D.C. |
| Mexico City | Ottawa | |

2. Draw a green line to show the boundaries between the U.S. and Canada. Remember that Alaska is part of the U.S.
3. Draw an orange line to show the boundary between the U.S. and Mexico.

# Finding Boundaries

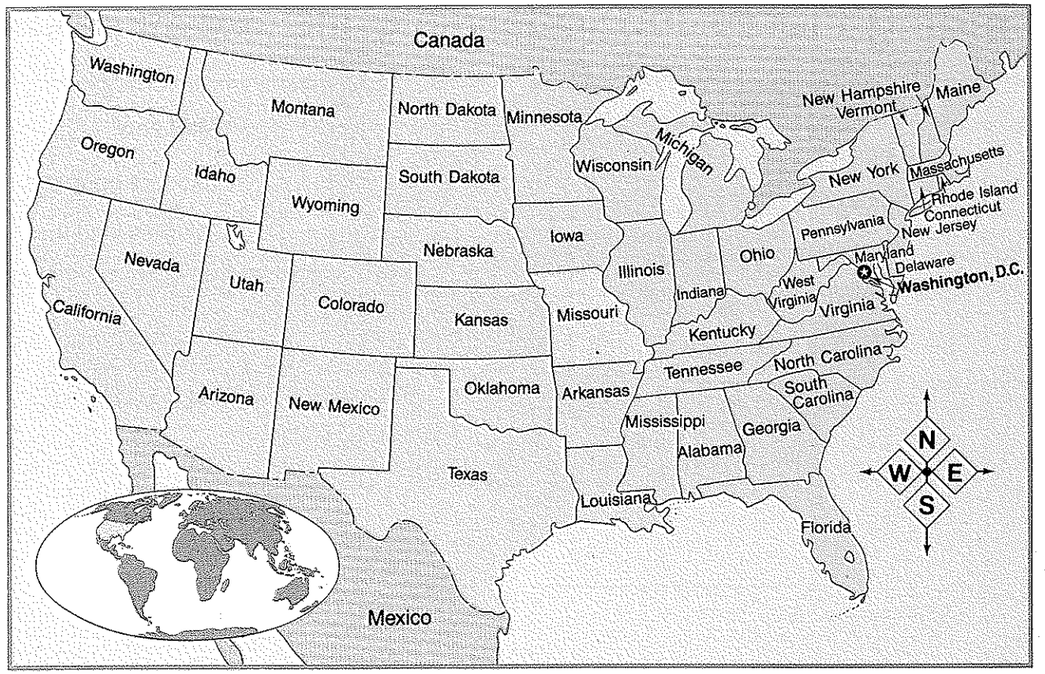


1. Name four U.S. states on this map that touch the boundary with Canada.

_____ _____

_____ _____

2. Name two states that touch the boundary with Mexico.

_____ _____

3. Name one state that touches each side of Missouri.

north _____ east _____

south _____ west _____



Name _____



## Skill Check

**Words I Know** **boundary** **state boundary** **national boundary** **national capital**

Draw the symbols for:

national boundary ☐ state boundary ☐ national capital ☐

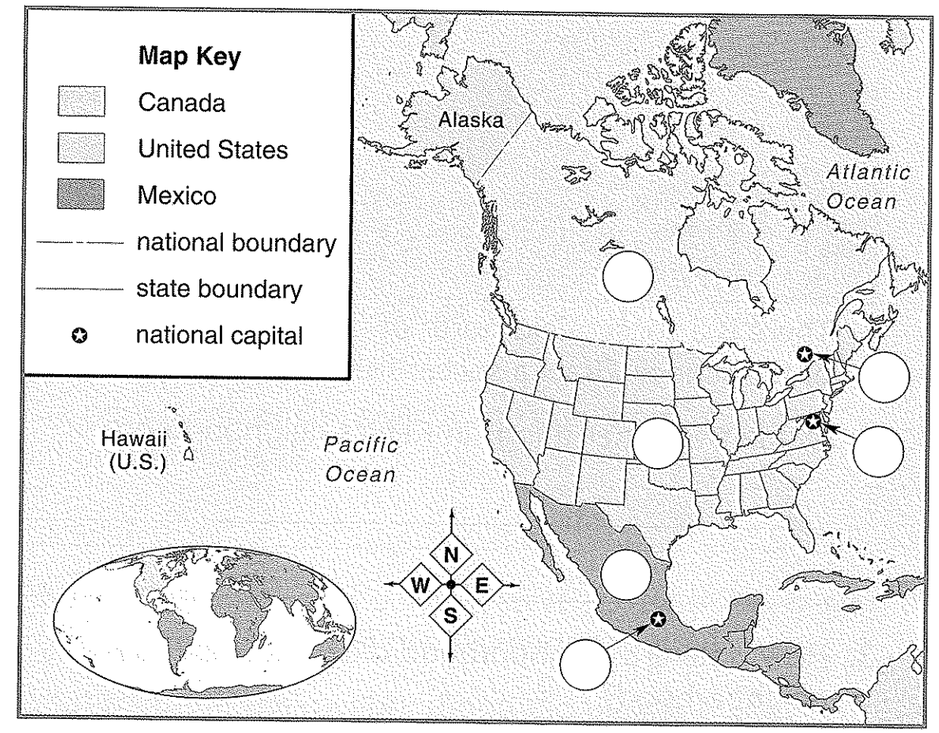


Write the number of each place on the map where it belongs.

(1) Canada
(2) United States
(3) Mexico
(4) Ottawa
(5) Washington, D.C.
(6) Mexico City

# Geography Themes Up Close

**Place** tells what a location is like. It tells what makes a location special.

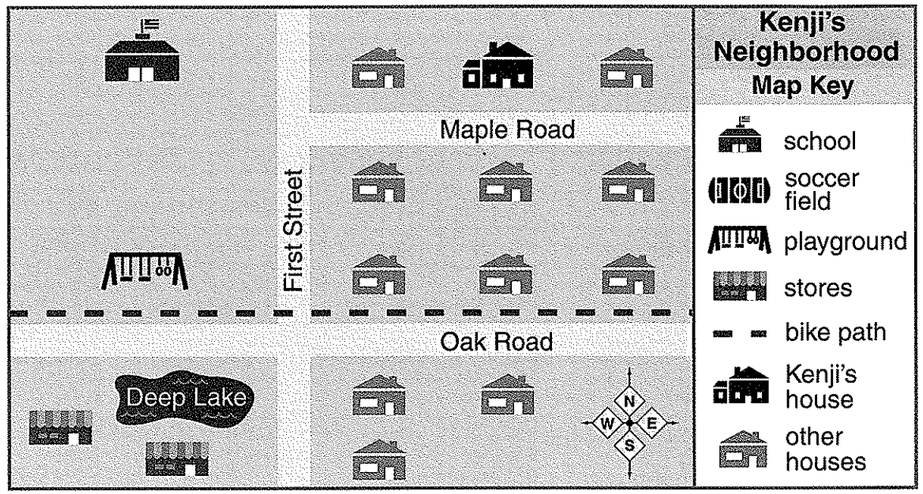


1. There is a soccer field north of the playground. It is south of the school. Draw a soccer field on the map.
2. Name two other things in Kenji's neighborhood.

_____

_____

3. How is Kenji's neighborhood different from your neighborhood?

_____

_____

_____



Place has things from nature like trees and rivers. Place also has things like houses that people build.

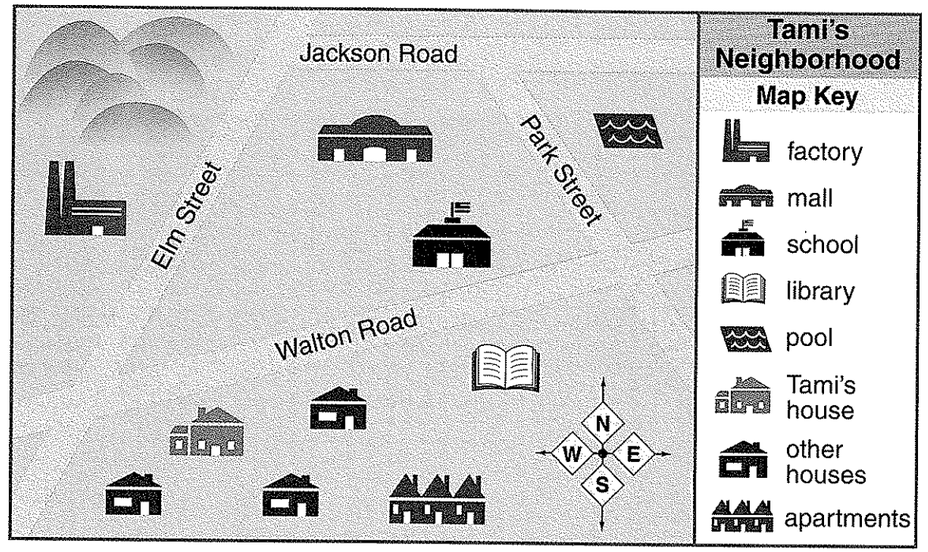


4. There are apartments south of the mall. Draw the apartments on the map.
5. The pool is east of the mall. Is the pool from nature or did people build it?

_____

6. Find the hills on the map. Mark an **N** on them if they are from nature. Mark a **P** if people made them.
7. What things in the neighborhood did people build?

_____

_____